9

LES NOMBRES JUSQU'À 10

1 Complète les files numériques.

0	1	2	3	4	5	6	7	8	9	10

0	1	2	3	4	5	6	7	8	9	10

2 Entoure sur chaque file numérique le nombre de formes.

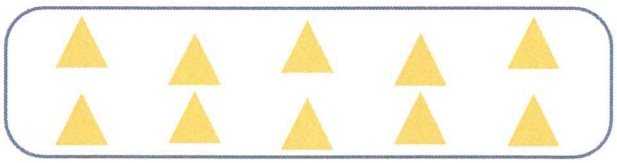

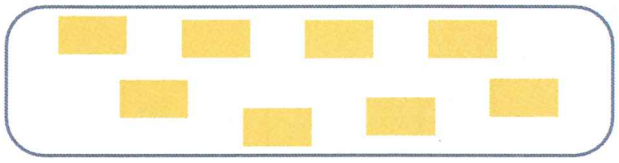

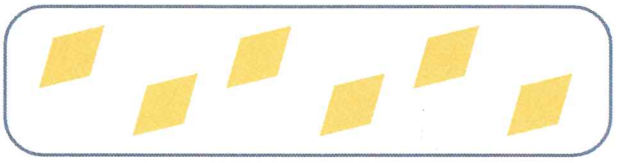

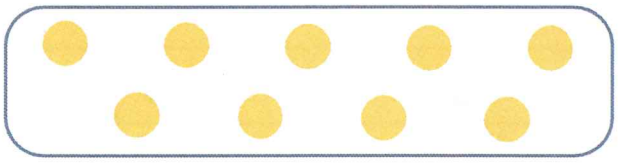

1	2	3	4	5	6	7	8	9	10

1	2	3	4	5	6	7	8	9	10

1	2	3	4	5	6	7	8	9	10

1	2	3	4	5	6	7	8	9	10

3 Écris le nombre de formes.

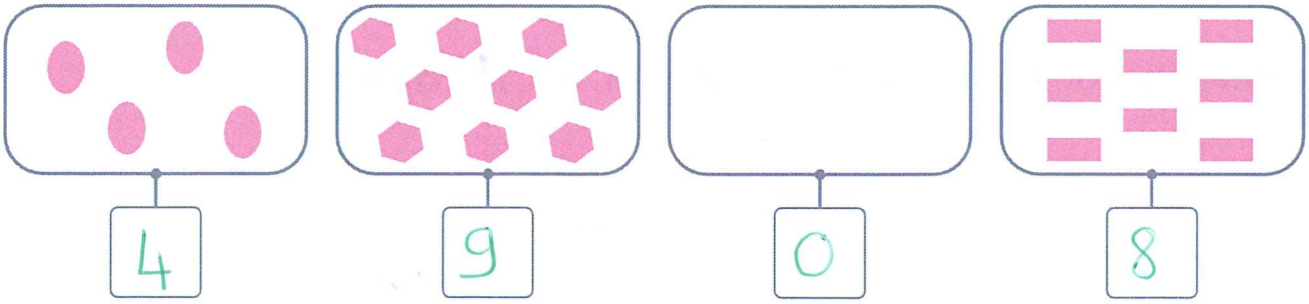

4 Dessine le nombre de jetons demandé.

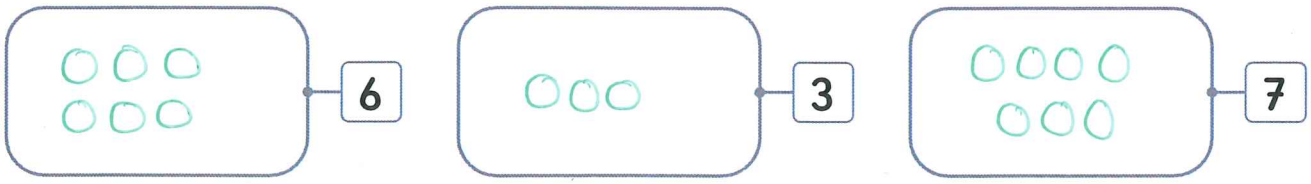

9

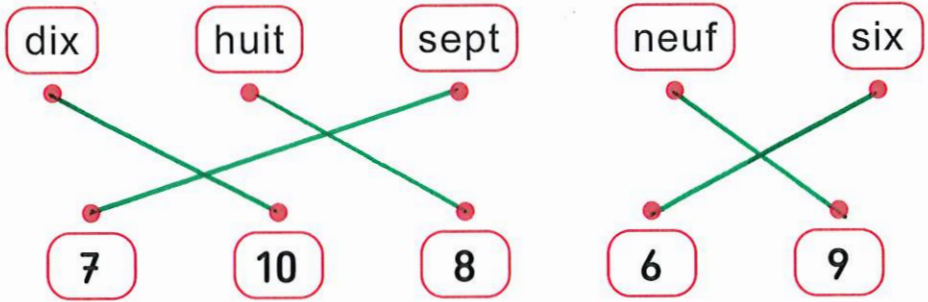

Relie :